Numbers 0 to 7

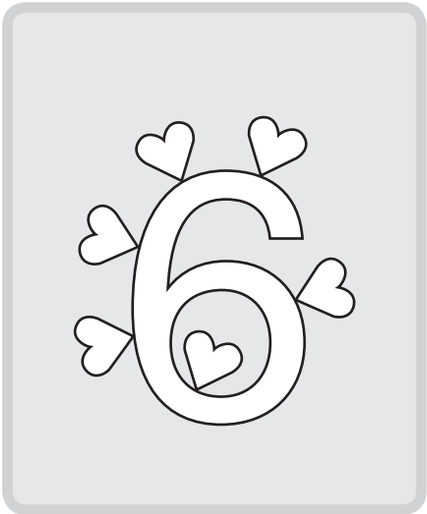

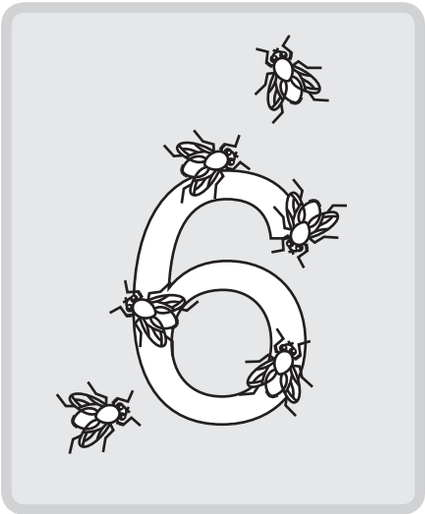

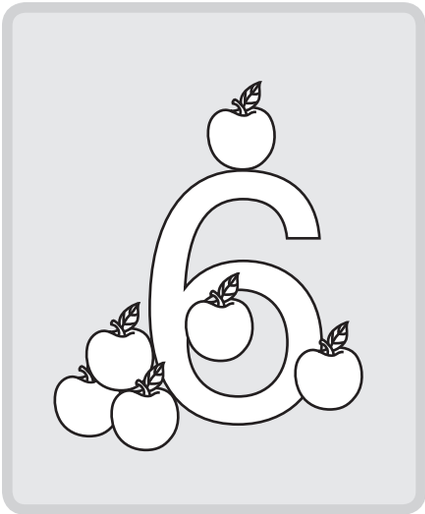

☐ Colour.

6 apples

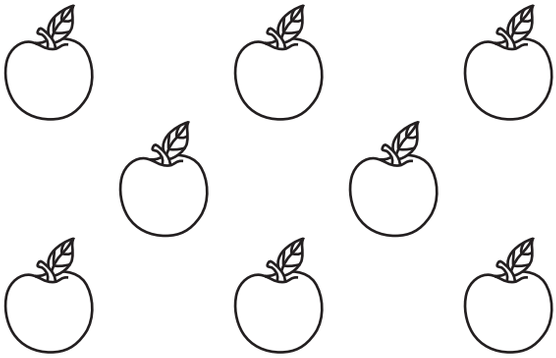

6 hearts

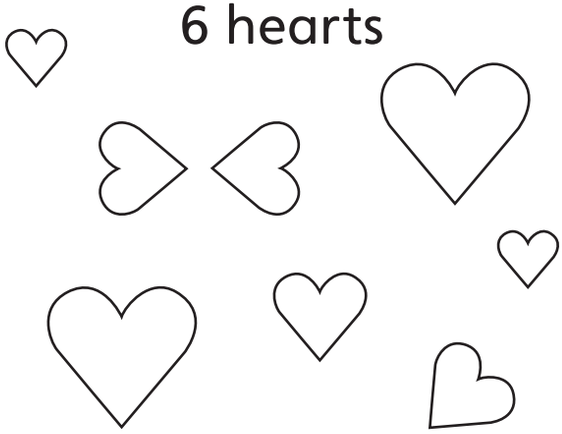

6 faces

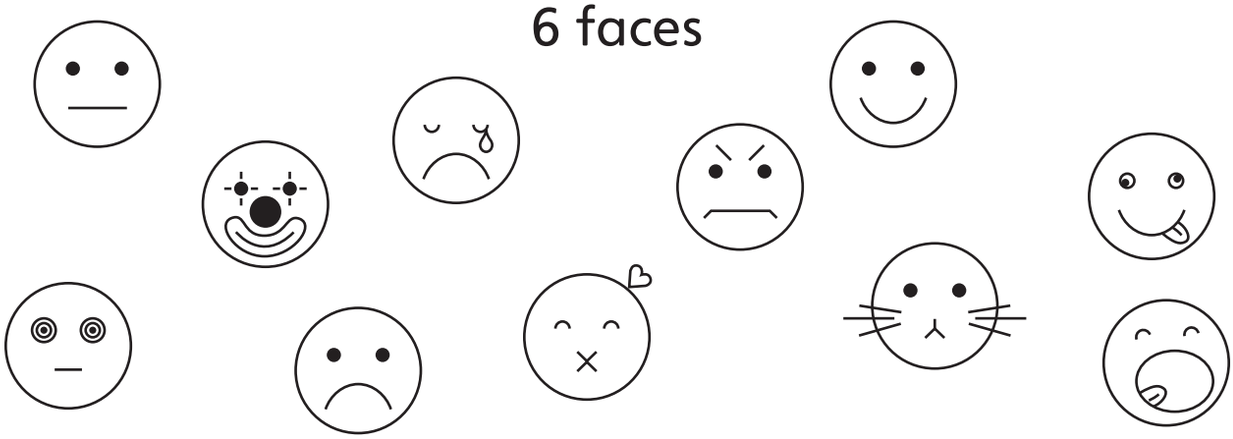

COPYRIGHT © 2017 JUMP MATH: NOT TO BE COPIED

CA 1.1 AP Unit 2 p8-42 V3.indd 17 27/04/2017 1:34:06 PM

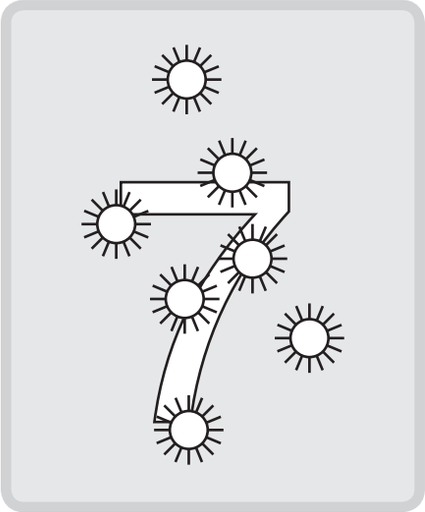

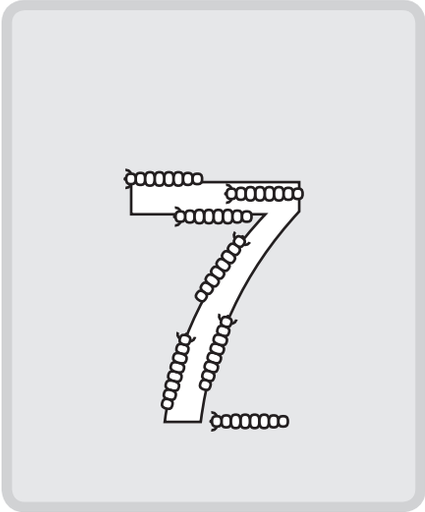

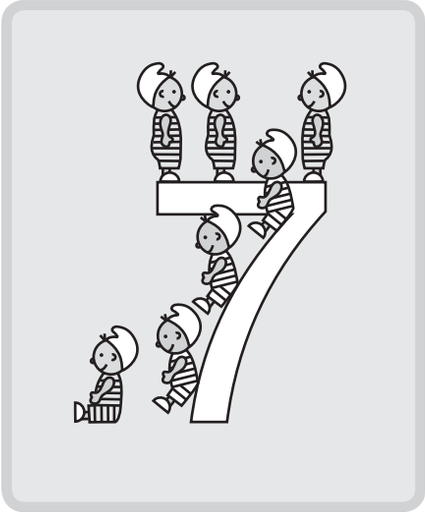

☐ Draw ✕ on 7 objects.

7 apples

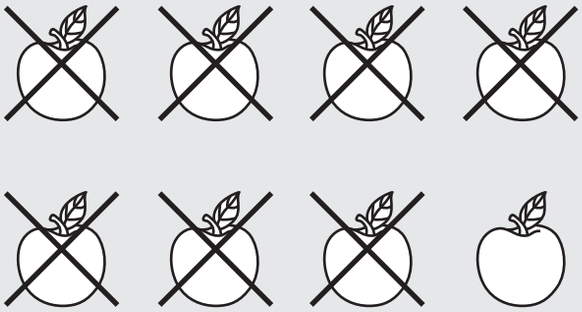

7 blocks

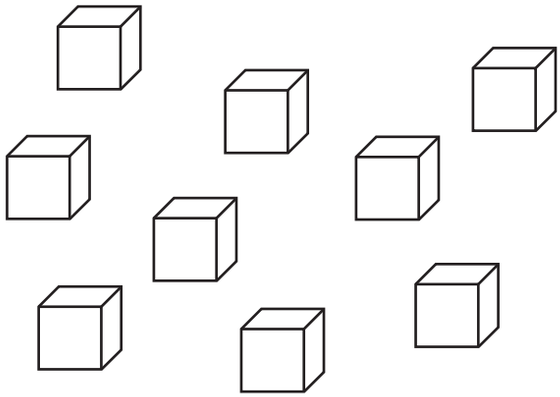

7 bananas

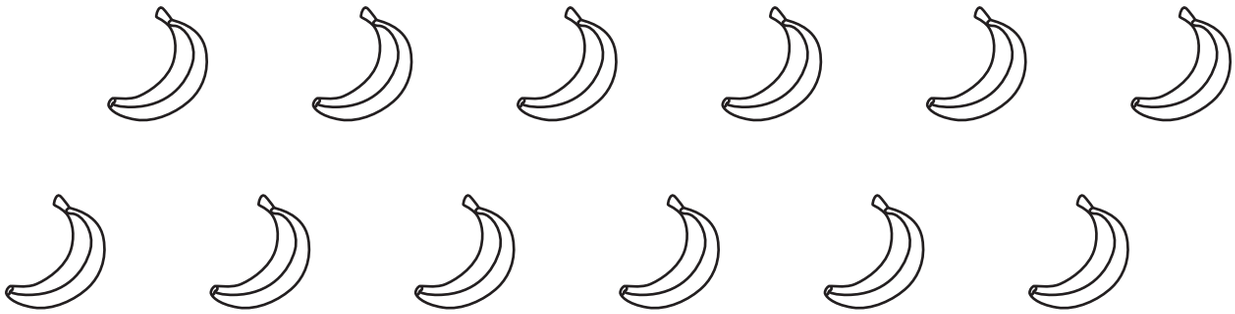

COPYRIGHT © 2017 JUMP MATH: NOT TO BE COPIED

CA 1.1 AP Unit 2 p8-42 V3.indd 18 27/04/2017 1:34:09 PM

Numbers 0 to 10

Are the numbers in counting order?

☐ Shade ☺ for yes. Shade ☹ for no.

3 4 5

3 5 4

5 7 6

6 7 8

6 4 5

9 8 7

7 8 9

5 6 7

COPYRIGHT © 2017 JUMP MATH: NOT TO BE COPIED

CA 1.1 AP Unit 2 p8-42 V3.indd 19 27/04/2017 1:34:09 PM

Writing Numbers

☐ Join the dots in order.

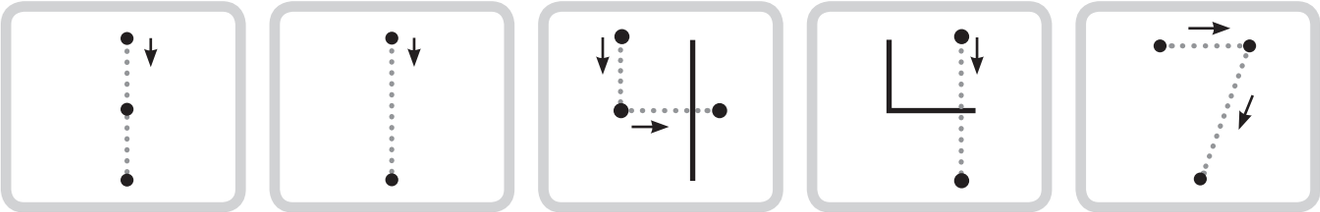

☐ Trace.

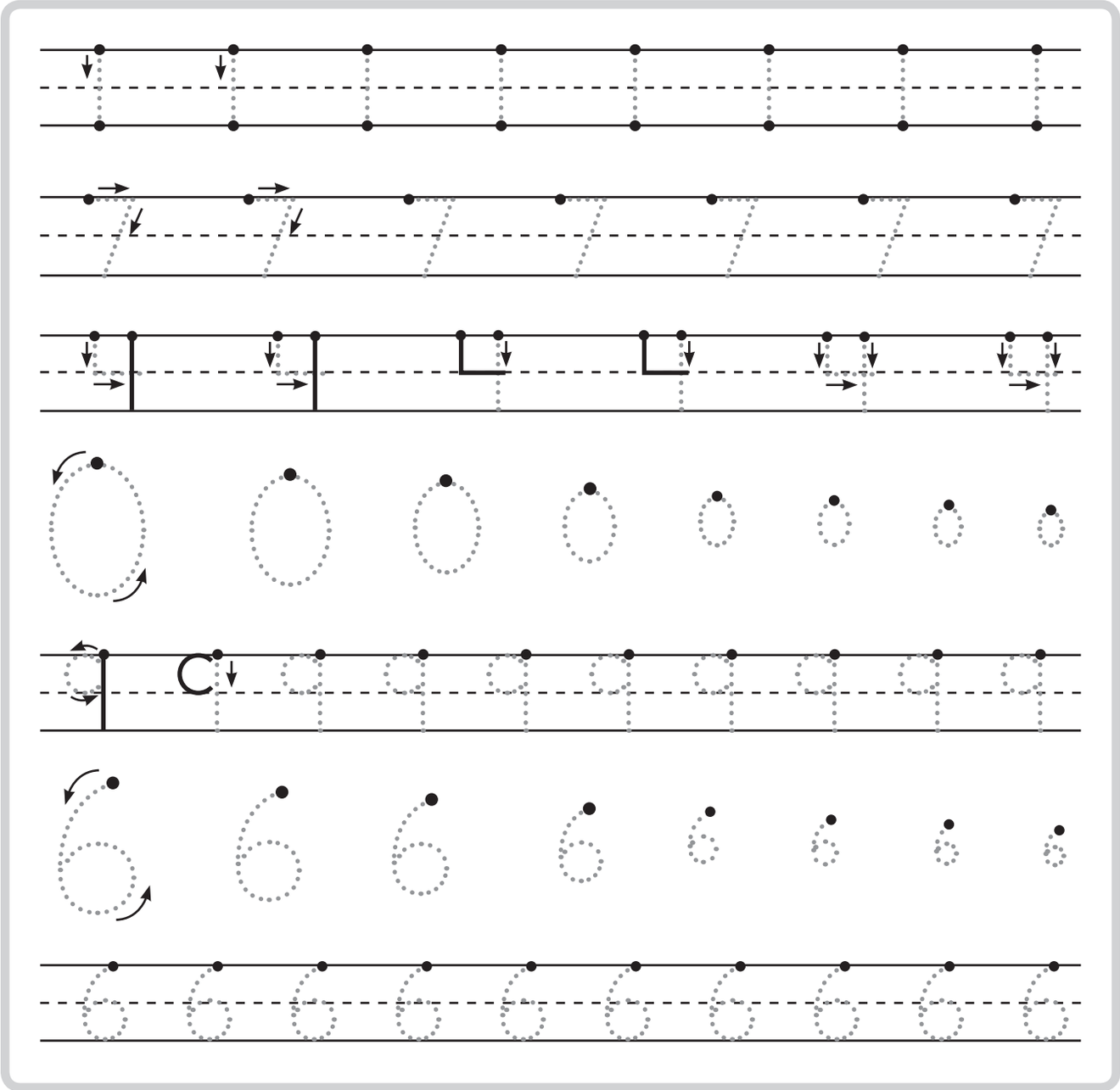

COPYRIGHT © 2017 JUMP MATH: NOT TO BE COPIED

CA 1.1 AP Unit 2 p8-42 V3.indd 20 27/04/2017 1:34:09 PM

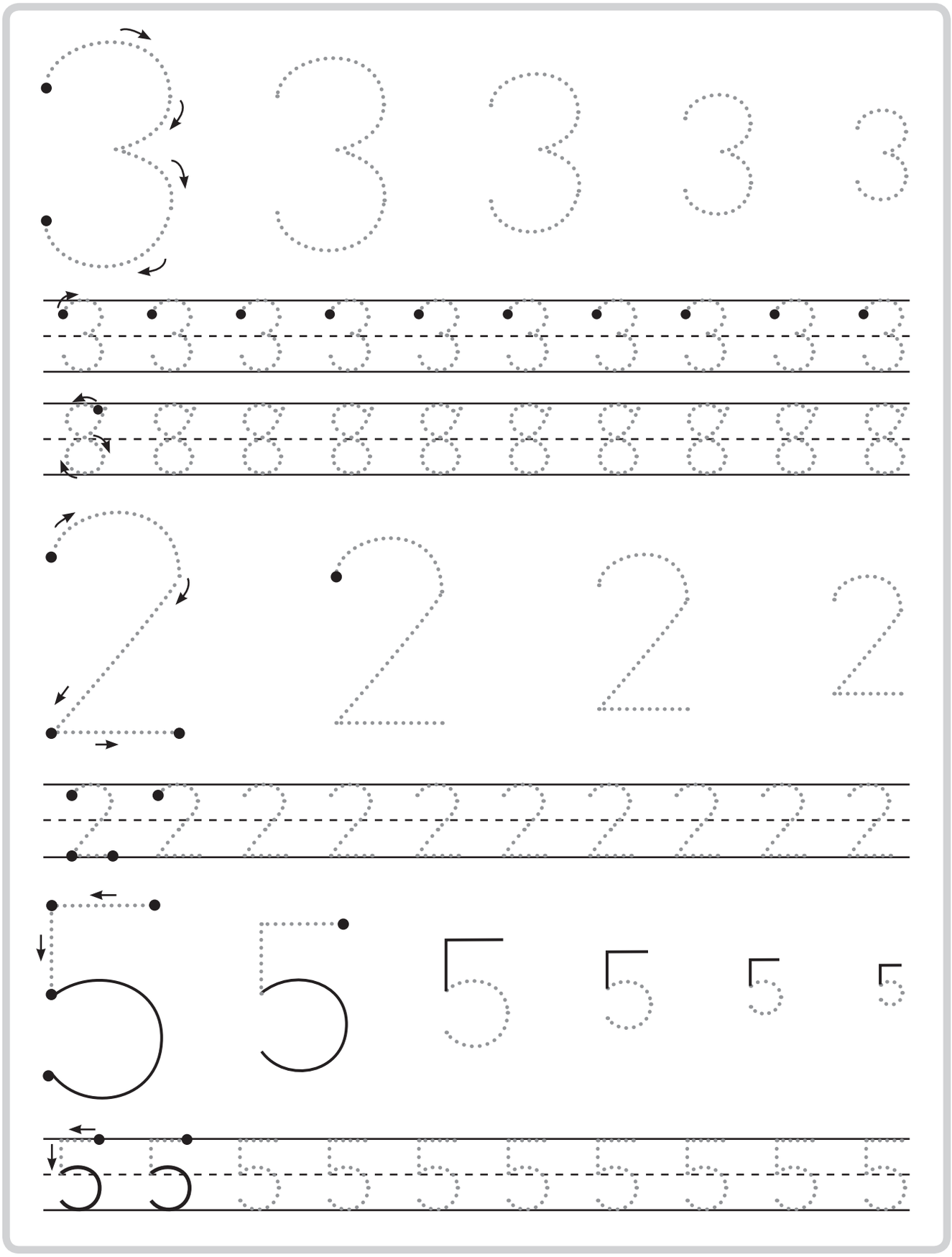

COPYRIGHT © 2017 JUMP MATH: NOT TO BE COPIED

CA 1.1 AP Unit 2 p8-42 V3.indd 21 27/04/2017 1:34:09 PM

How many legs?

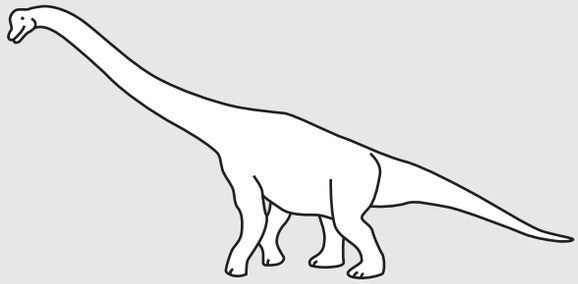

2 4 6 8

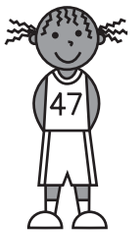

2 4 6 8

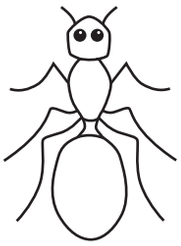

2 4 6 8

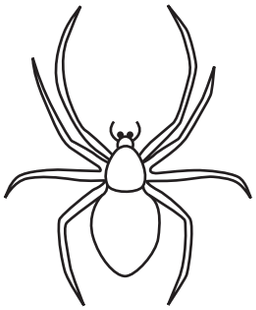

2 4 6 8

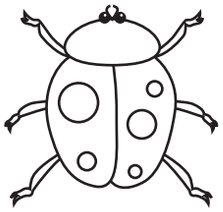

2 4 6 8

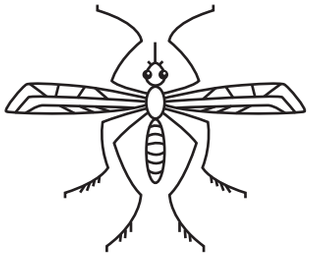

2 4 6 8

Bonus: Insects have 6 legs. Circle the insects.

COPYRIGHT © 2017 JUMP MATH: NOT TO BE COPIED

CA 1.1 AP Unit 2 p8-42 V3.indd 22 27/04/2017 1:34:12 PM

0 1 2 3 4 5 6 7 8 9

☐ Circle the number.

3 (6)	4 4	5 5
9 9	8 8	3 3
6 6	4 4	2 2
7 7 7 7	7 7 8 8	

Bonus

0 2 5 6 8 0 3 7

COPYRIGHT © 2017 JUMP MATH: NOT TO BE COPIED

CA 1.1 AP Unit 2 p8-42 V3.indd 23 27/04/2017 1:34:12 PM

Counting Using a Chart

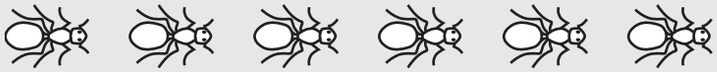

How many ants?

1 2 3 4 5 6 7 8 9 10

There are __6__ ants.

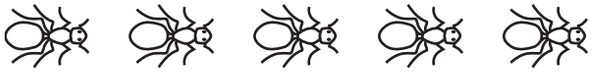

1 2 3 4 5 6 7 8 9 10

There are _____ ants.

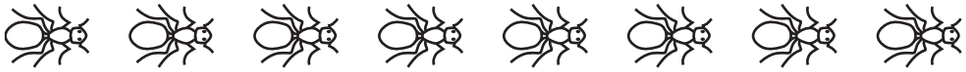

1 2 3 4 5 6 7 8 9 10

There are _____ ants.

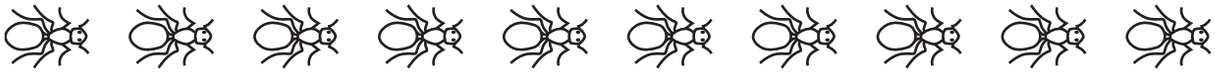

1 2 3 4 5 6 7 8 9 10

There are _____ ants.

COPYRIGHT © 2017 JUMP MATH: NOT TO BE COPIED

CA 1.1 AP Unit 2 p8-42 V3.indd 24 27/04/2017 1:34:14 PM

How many blocks?

1	2	3	4	5	6	7	8	9	10

There are __7__ blocks.

1	2	3	4	5	6	7	8	9	10

There are _____ blocks.

1	2	3	4	5	6	7	8	9	10

There are _____ blocks.

1	2	3	4	5	6	7	8	9	10

There are _____ blocks.

COPYRIGHT © 2017 JUMP MATH: NOT TO BE COPIED

CA 1.1 AP Unit 2 p8-42 V3.indd 25 27/04/2017 1:34:14 PM

Counting Objects in Different Arrangements

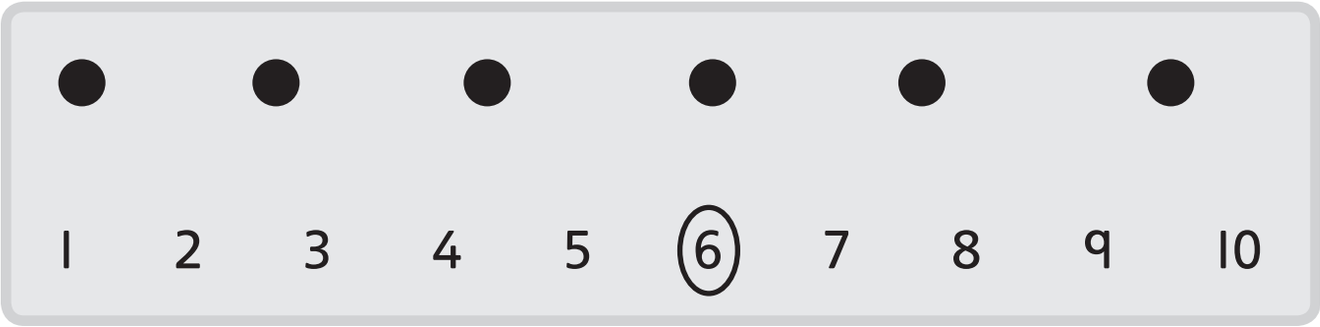

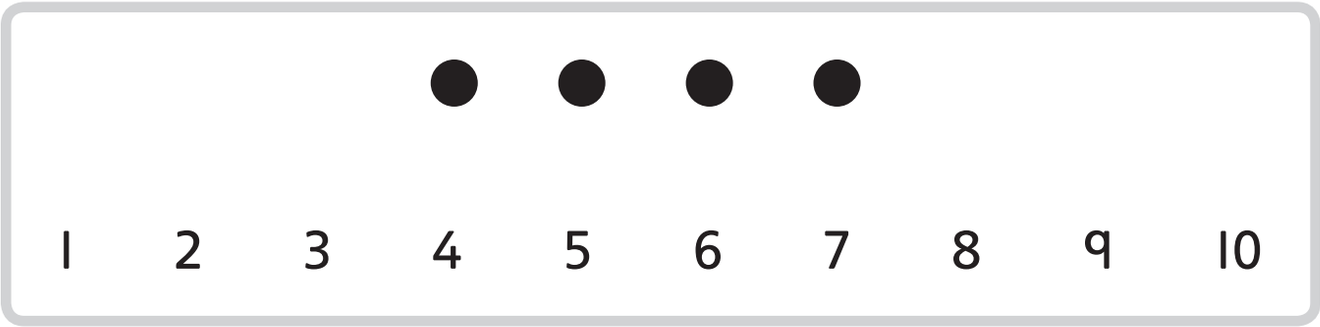

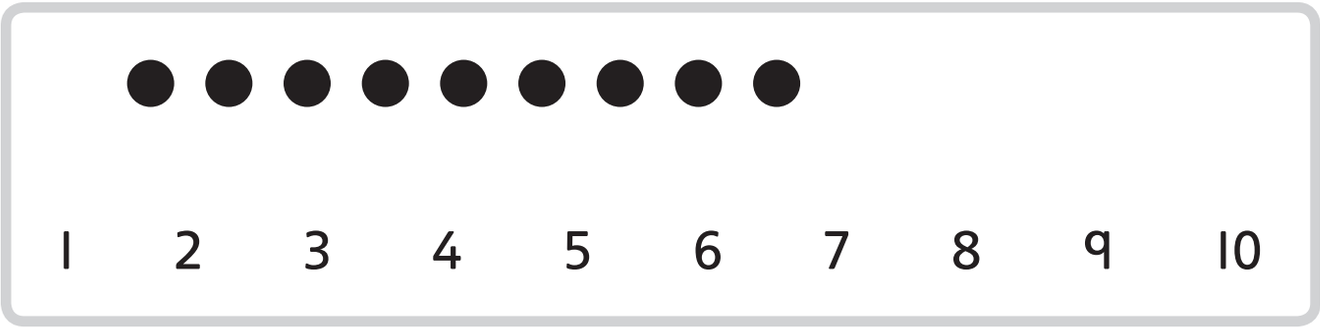

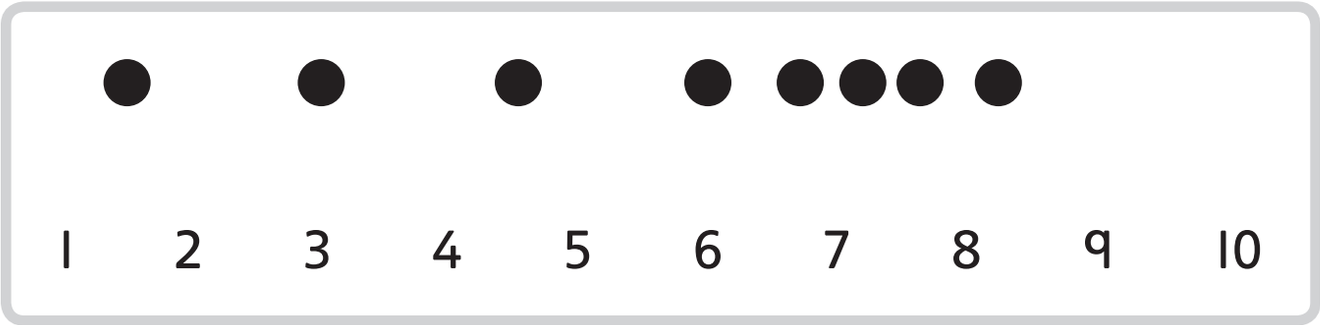

☐ Count the dots from left to right (➡).
☐ Circle the number that shows how many dots.

Bonus: Count the same dots from right to left (⬅).
Make sure you get the same answer.

COPYRIGHT © 2017 JUMP MATH: NOT TO BE COPIED

CA 1.1 AP Unit 2 p8-42 V3.indd 26 27/04/2017 1:34:14 PM

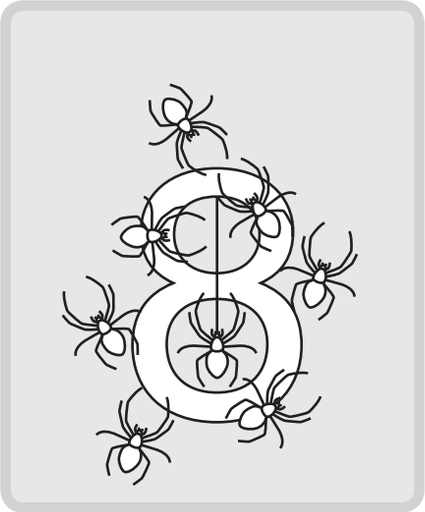

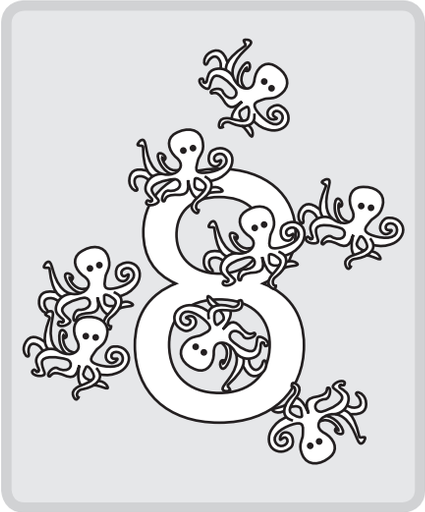

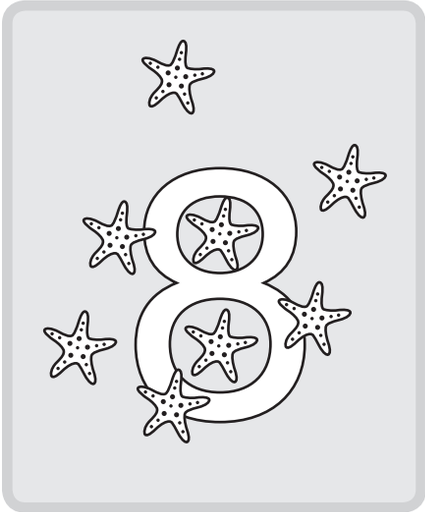

☐ Circle.

8 spiders

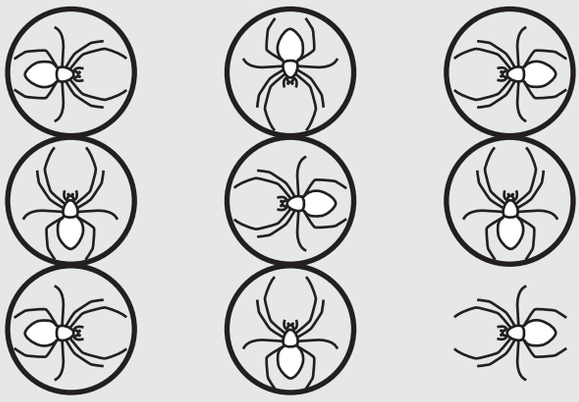

8 dots

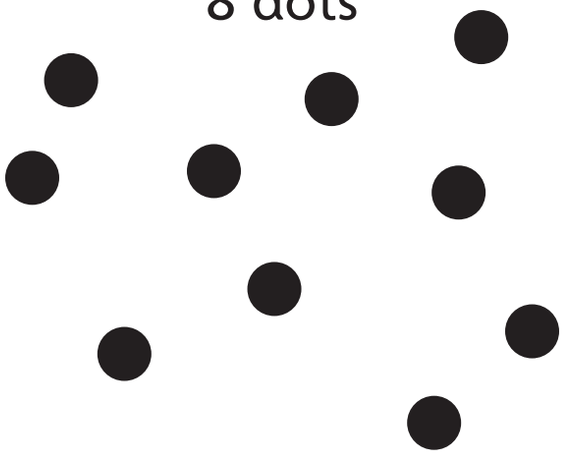

8 cats

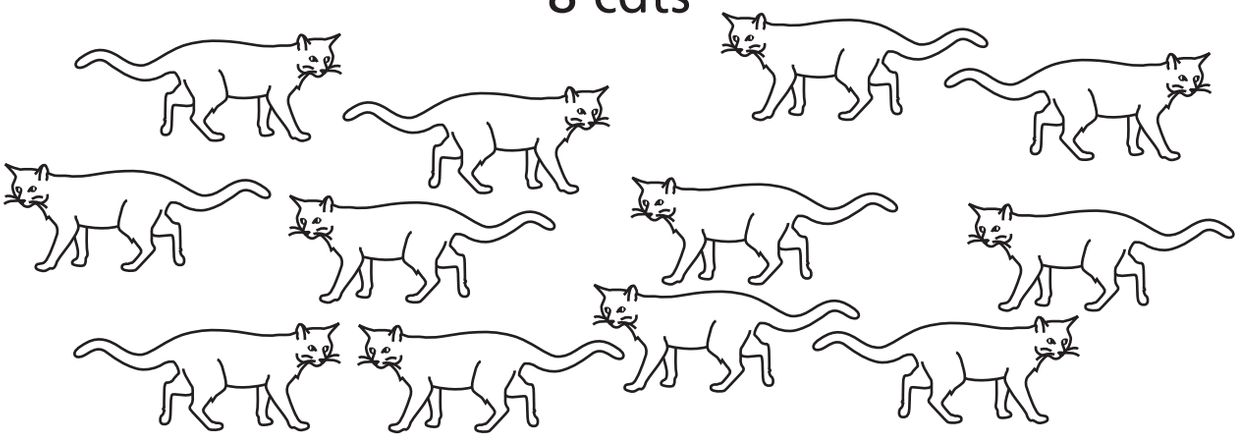

COPYRIGHT © 2017 JUMP MATH: NOT TO BE COPIED

CA 1.1 AP Unit 2 p8-42 V3.indd 27 27/04/2017 1:34:16 PM

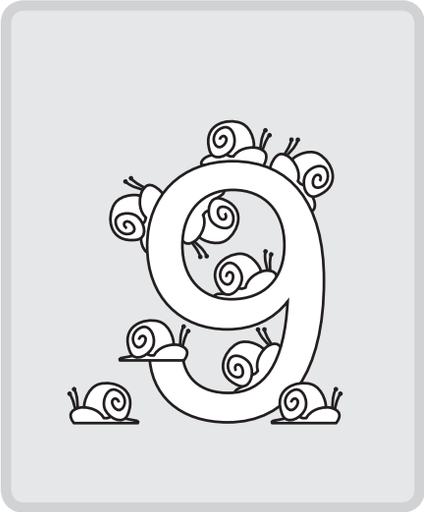

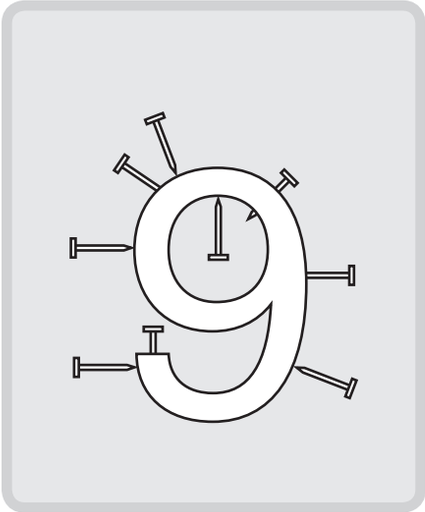

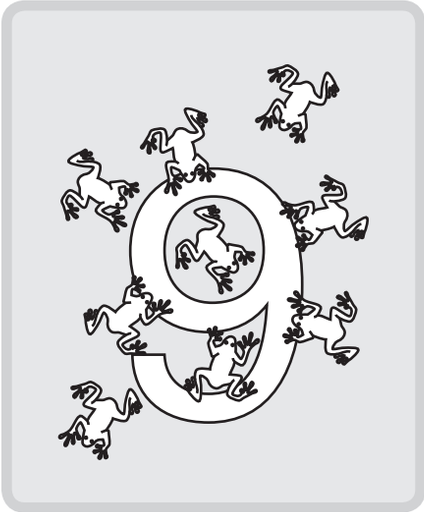

☐ Colour.

9 snails

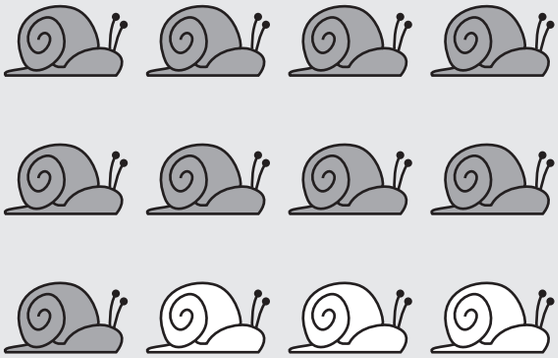

9 nails

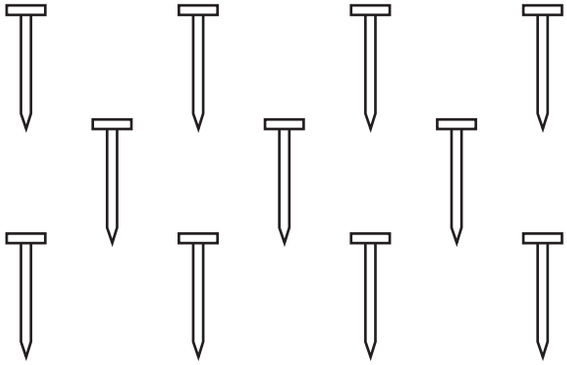

9 frogs

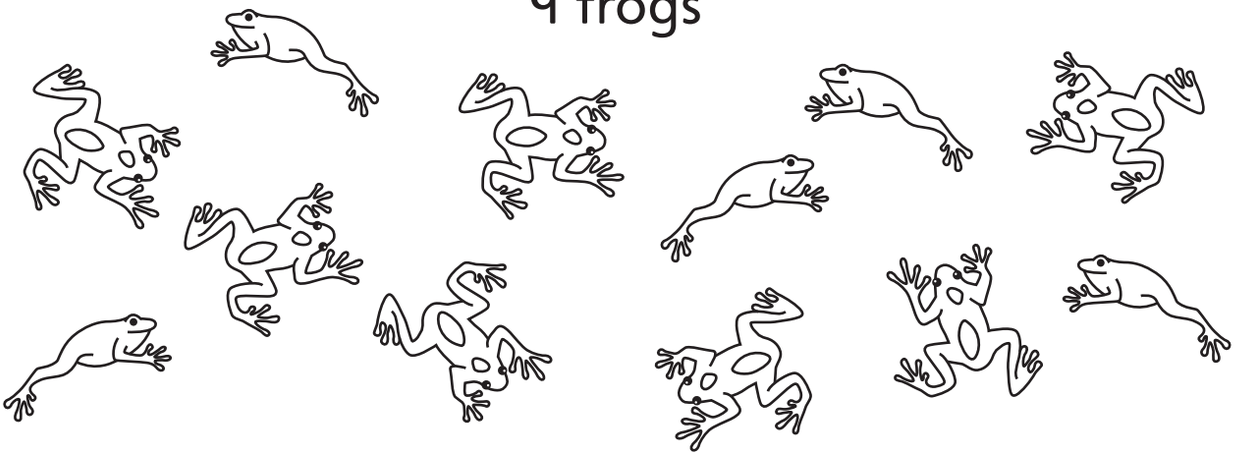

COPYRIGHT © 2017 JUMP MATH: NOT TO BE COPIED

CA 1.1 AP Unit 2 p8-42 V3.indd 28 27/04/2017 1:34:19 PM